Name:_____

CCSS 2.NBT.1 Understand place value
Primer, Prerequisite

Place Value

Directions: Write how many hundreds, tens, and ones are shown by the base blocks. Then write the number.

1.

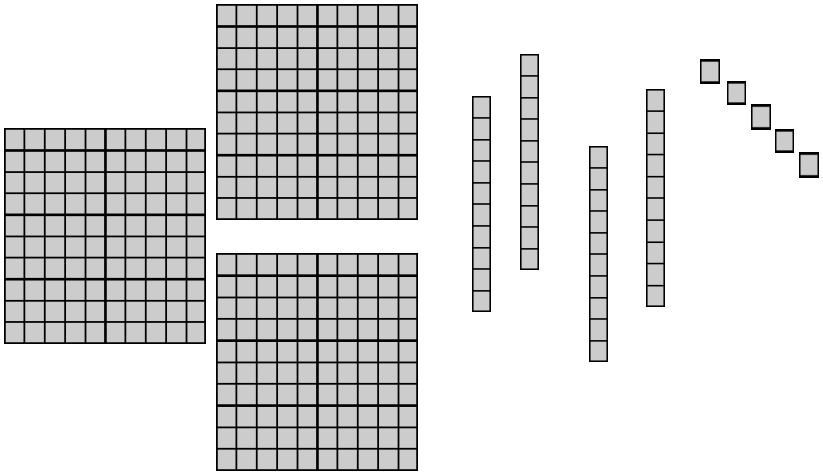

hundreds	tens	ones

_____

2.

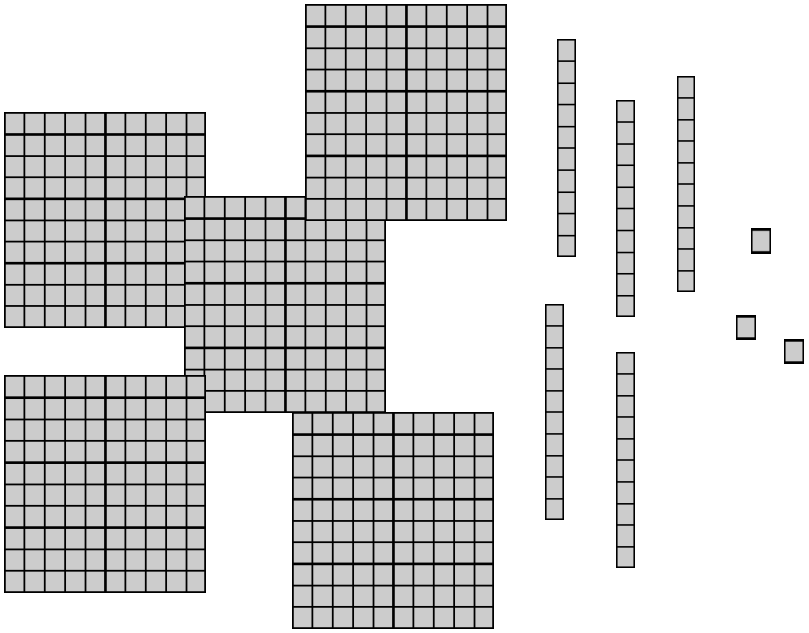

hundreds	tens	ones

_____

© www.2ndgradeworksheets.net

Name:_____

CCSS 2.NBT.1 Understand place value
Primer, Prerequisite

Place Value

Directions: Write how many hundreds, tens, and ones are shown by the base blocks. Then write the number.

3.

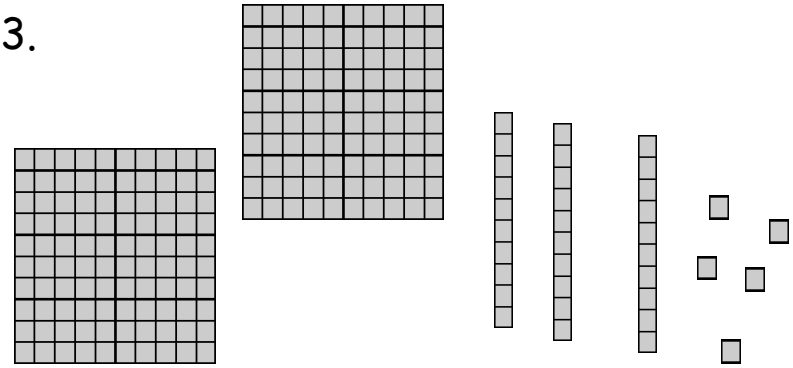

hundreds	tens	ones

_____

4.

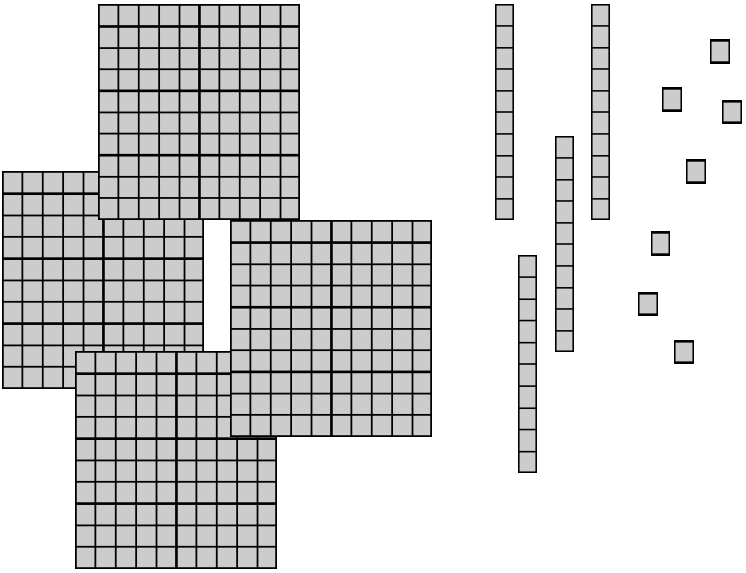

hundreds	tens	ones

_____

5.

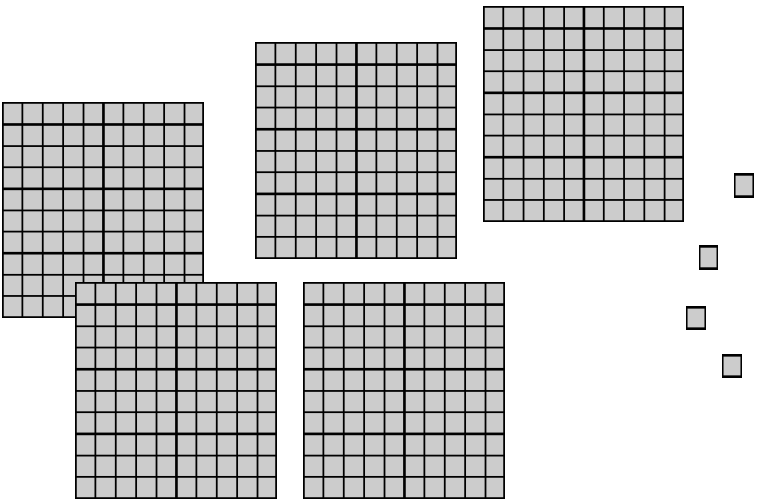

hundreds	tens	ones

_____

© www.2ndgradeworksheets.net