Name:_____

CCSS 2.NBT.1 Understand that the three digits of a three-digit number represent amounts of hundreds, tens, and ones...

Place Value

Directions: Make the largest number possible with the given digits. Write the number in the boxes.

1. **4 6 7**

2. **3 9 7**

3. **4 8 3**

4. **8 2 7**

5. **0 3 1**

6. **6 8 3**

____ I double checked my work.

© www.2ndgradeworksheets.net

Name:_____

CCSS 2.NBT.1 Understand that the three digits of a three-digit number represent amounts of hundreds, tens, and ones...

Place Value

Directions: Make the largest number possible with the given digits. Write the number in the boxes.

1. **6 5 4**

2. **3 9 6**

3. **8 8 9**

4. **5 6 8**

5. **1 0 4**

6. **9 1 2**

____ I double checked my work.

© www.2ndgradeworksheets.net