Name:_____

CCSS 2.NBT.1 Understand that the three digits of a three-digit number represent amounts of hundreds, tens, and ones...

Place Value

Directions: Make the largest number possible with the given digits. Write the number in the boxes.

1. **4 8 6**

2. **2 3 7**

3. **6 0 3**

4. **5 9 1**

5. **8 5 4**

6. **0 7 3**

____ I double checked my work.

© www.2ndgradeworksheets.net

Name:_____

CCSS 2.NBT.1 Understand that the three digits of a three-digit number represent amounts of hundreds, tens, and ones...

Place Value

Directions: Make the largest number possible with the given digits. Write the number in the boxes.

1. **4 5 0**

2. **5 5 7**

3. **4 8 9**

4. **4 6 3**

5. **7 3 4**

6. **8 1 5**

____ I double checked my work.

© www.2ndgradeworksheets.net