Name:_____

CCSS 2.MD.7 Tell and write time from analog and digital clocks to the nearest….

Telling Time to Five Minutes

Directions: Draw in the minute and hour hands to match the digital time.

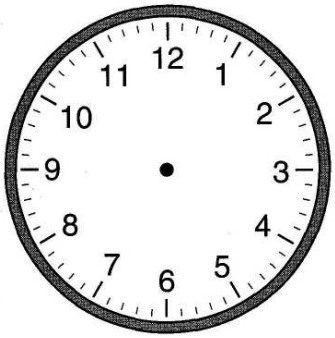

8:35

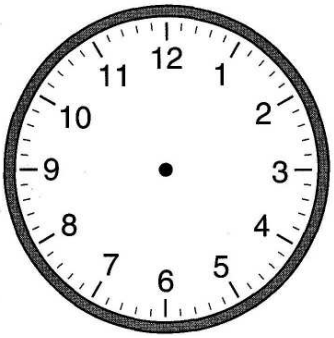

7 :05

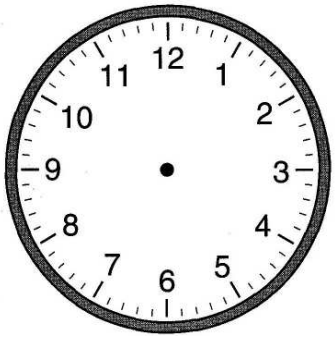

4:20

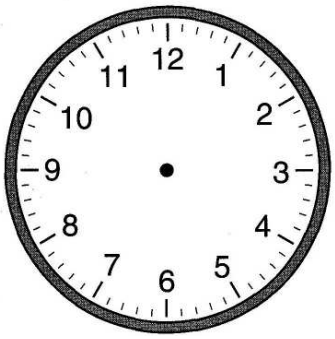

11:40

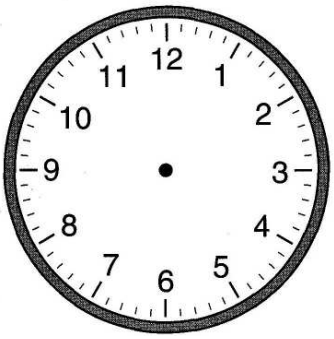

10: 25

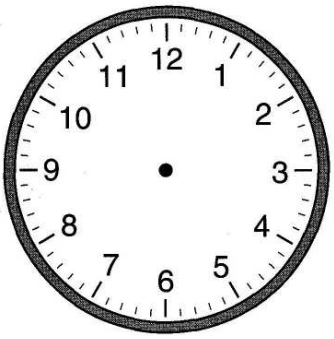

1: 55

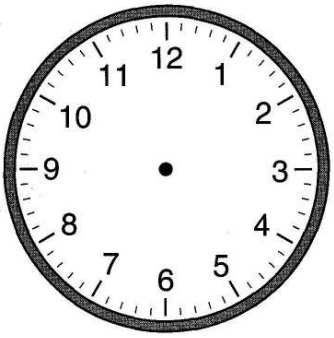

12: 00

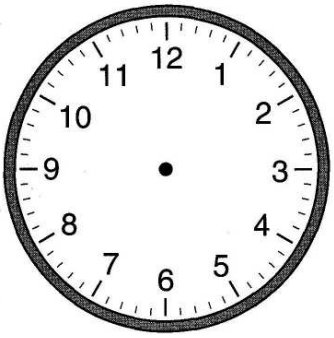

5: 10

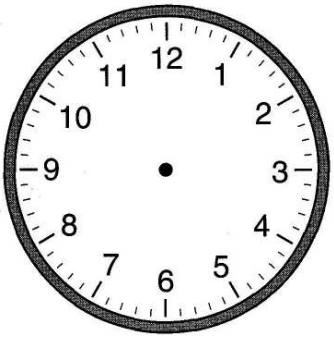

3:15

© www.2ndgradeworksheets.net